Sample Lesson #3

1.	How many sides does this two-dimensional shape have?	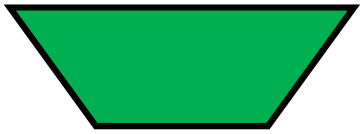	1.G.1
2.	Find the missing numbers.	7 + __?__ = 11 11 – 7 = __?__	1.OA.4
3.	What time is it? Fill in the digital clock.	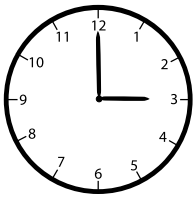	1.MD.3
4.	How many units long is the window?		1.MD.2
5.	The number 57 has __?__ tens and __?__ one(s).		1.NBT.2
6.	Start at 13. Count back 2. Write the difference.		1.OA.5
7.	Find the difference.	40 – 40 = __?__	1.NBT.6
8.	How much money is this?	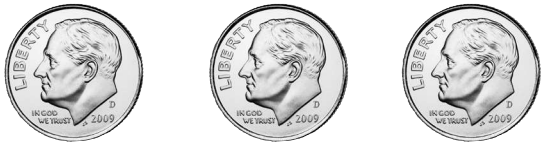	2.MD.8 (Prep)
9.	Circle the shape that has one-half shaded.		1.G.3
10.	What comes between 54 and 56?		1.NBT.1

1.G.1

1.

1.OA.4

2.

7 + ____ = 11

11 – 7 = ____

1.MD.3

3.

_____ : _____

1.MD.2

4.

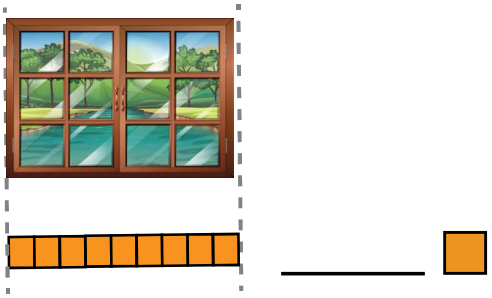

_____

1.NBT.2

5.

_____ tens _____ ones

1.OA.5

6.

13 – 2 = ____

1.NBT.6

7.

40 – 40 = ____

2.MD.8 (Prep)

8.

1.G.3

9.

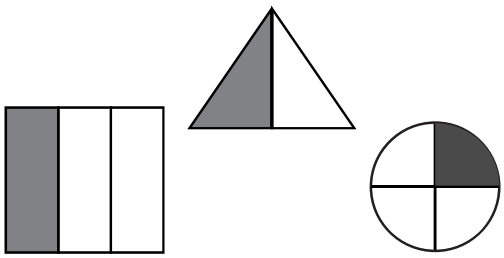

1.NBT.1

10.

54, ___, 56